Name: Wittje 12.03.2019

① Konstruiere das Dreieck nach SSS, a = 5cm, b = 6cm, c = 7cm / 10

② Konstruiere das Dreieck nach WSW, $\alpha = 40^\circ$, $\beta = 40^\circ$, c = 7cm / 10

③ Konstruiere das Dreieck. $\beta = 33^\circ$, $\gamma = 40^\circ$, a = 4cm / 10

Angaben zu den Urhebern und Lizenzbedingungen der einzelnen Bestandteile dieses Dokuments finden Sie unter
https://www.tutory.de/entdecken/dokument/7b37f41b

④ Konstruiere das Dreieck. a = 10cm, b = 9cm, c = 11cm / 10

Punkte: **/ 40**	Note	Unterschrift

Unterschrift Erziehungsberechtigte

Angaben zu den Urhebern und Lizenzbedingungen der einzelnen Bestandteile dieses Dokuments finden Sie unter
https://www.tutory.de/entdecken/dokument/7b37f41b