① Gib den gefärbten Anteil als Bruch und als Prozentsatz an. / 6

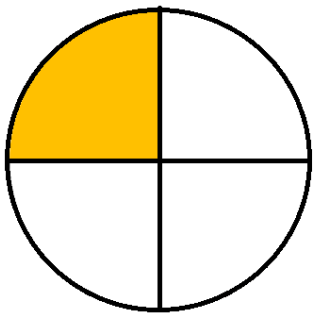

= %

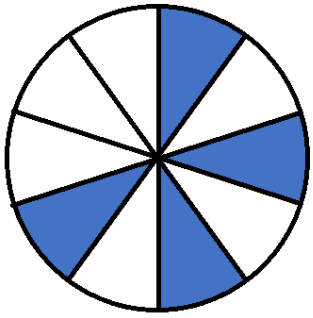

= %

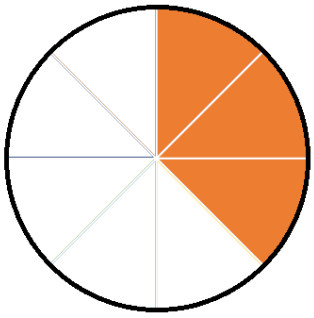

= %

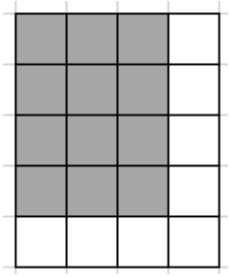

= %

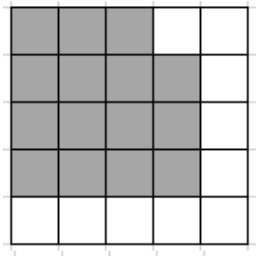

= %

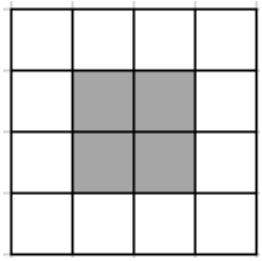

= %

② Berechne die fehlenden Werte / 4½

Prozentsatz	%	5%	%	18%
Dezimalzahl			0,3	0,18
Bruch	$\frac{12}{100}$			

Angaben zu den Urhebern und Lizenzbedingungen der einzelnen Bestandteile dieses Dokuments finden Sie unter
https://www.tutory.de/entdecken/dokument/kopie-von-klassenarbeit-prozentrechnung-v2-1

③ Berechne die fehlenden Werte / 9

a) 12€ von 240€ sind _____ %

b) 35% von 800€ sind _____ €

c) 16kg von 320kg sind _____ %

d) 13% von 200ml sind _____ ml

e) 5% sind 17€ von _____ €

f) 21% sind 63kg von _____ kg

④ Eine Flasche mit 750ml Orangennektar enthält 15% Fruchtanteil. Der Rest ist Wasser. / 4

a) Wie viel ml Fruchtanteil enthält die Flasche?

b) Leon sagt, in meiner Flasche, sind sogar 24% Fruchtanteil. Wie viel ml Fruchtanteil hat Leon in seiner 750ml Flasche?

Angaben zu den Urhebern und Lizenzbedingungen der einzelnen Bestandteile dieses Dokuments finden Sie unter
https://www.tutory.de/entdecken/dokument/kopie-von-klassenarbeit-prozentrechnung-v2-1

⑤ Anna und Yaren gehen shoppen. / 6
Anna kauft in einem Laden, indem es 25% auf alle Artikel gibt.
Yaren kauft in einem anderen Laden. dort hat sie einen Coupongutschein, der ihr 17% Rabatt auf ihren gesamten Einkauf gewährt.

a) Anna kauft eine Hose, welche ursprünglich 80€ gekostet hat, ein T-Shirt für ehemals 27€ und Schuhe, deren damaliger Preis bei 79€ lag.
Wie viel muss sie an der Kasse bezahlen?
b) Yaren kauft eine Haarbürste für 12€, Lippenstift für 9€, Schminke für 13€ und Parfum für 39€.
Der Rabatt wird an der Kasse erst berechnet. Wie viel € muss Yaren bezahlen?

⑥

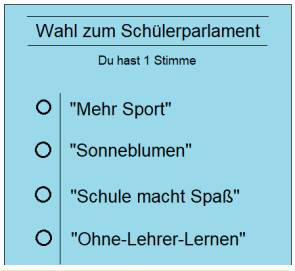

In der Beethoven-Schule haben die Schüler vier Parteien zusammengestellt, um ein Schülerparlament mit 15 Sitzen zu wählen. / 6

a) Wie viel Prozent der Stimmen haben die Parteien gewonnen?
b) Wie sollten deiner Meinung nach die 15 Sitze verteilt werden? Begründe.

Wahlergebnis für die Partei

"Schule macht Spaß":	135 Stimmen
"Sonnenblumen":	113 Stimmen
"Mehr Sport":	98 Stimmen
"Ohne-Lehrer-Lernen":	32 Stimmen

Angaben zu den Urhebern und Lizenzbedingungen der einzelnen Bestandteile dieses Dokuments finden Sie unter
https://www.tutory.de/entdecken/dokument/kopie-von-klassenarbeit-prozentrechnung-v2-1

Nebenrechnungen

Notenspiegel						
Note	1	2	3	4	5	6
Punkte	32	28½	21½	14	7	0

Punkte: **/ 35½**	Note	Unterschrift

Angaben zu den Urhebern und Lizenzbedingungen der einzelnen Bestandteile dieses Dokuments finden Sie unter
https://www.tutory.de/entdecken/dokument/kopie-von-klassenarbeit-prozentrechnung-v2-1